Word Wizard

New word Lunar

Symbol/picture

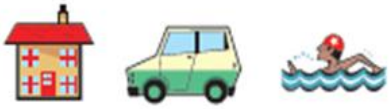

b, c, t It starts with …

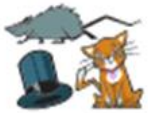

It rhymes with …

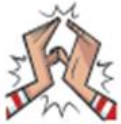

It has … syllables

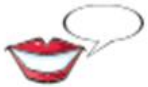

Say the word to your partner

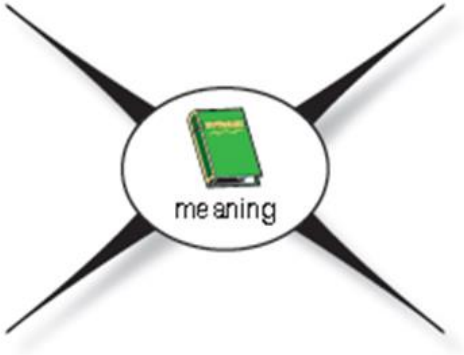

Use the word in a sentence ……

……

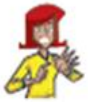

Action

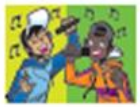

Song or Rap

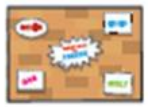

Word Wall

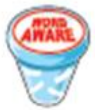

Word Pot

Speechmark WORD AWARE © Stephen Parsons & Anne Bonsignore. This page may be photocopied for instructional use only.

Friday 5th March 2021
In Science, I am learning about the moon and why it changes shape?
Can you explain the lunar cycle?

Lunar cycle satellite orbit reflect surface crater.

Think about these questions.
Why is the moon described as a satellite?
Can the moon support life? Why?- think about what living th
The moon has lots of craters on its surface. What do you th them?

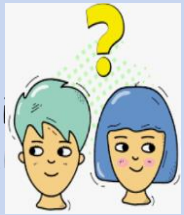

The moon looks so bright in the sky at night- Why?

The moon is a natural satellite of the earth and is a place with no air, no water and no life. It has lots of craters, many of which can be seen with the naked eye, from where it has been hit by meteors.
It is brightly lit in the night sky not because it emits its own light but because it reflects the light of the sun.

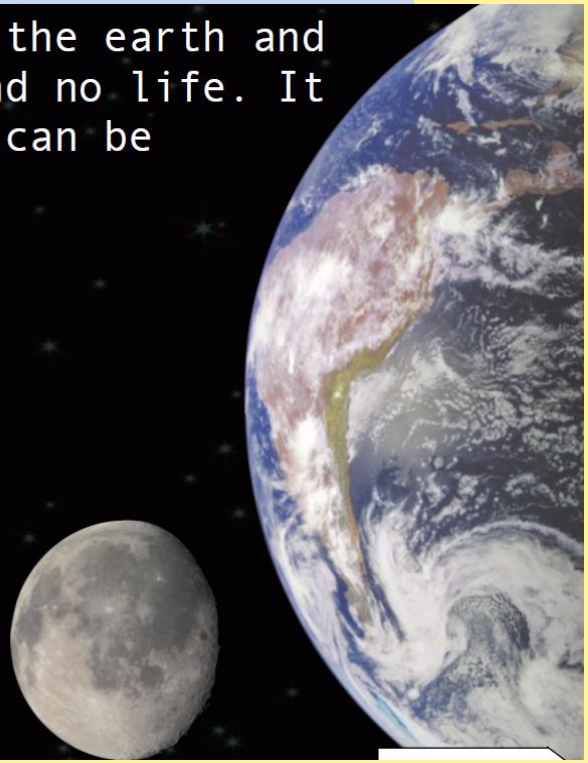

It orbits the earth once every 28 days and as it does so it appears to change shape because of the direction of the sun.

Answer the questions.

Paraphrase the questions in your answers.

Use the correct punctuation!

Friday 5th March 2021

In Science, I am learning about the moon and why it changes shape?

Can you explain the lunar cycle?

Lunar cycle satellite orbit reflect surface crater.

- What does waxing and waning mean?
- What is the difference between a crescent and a gibbous moon?

Shapes of the Moon

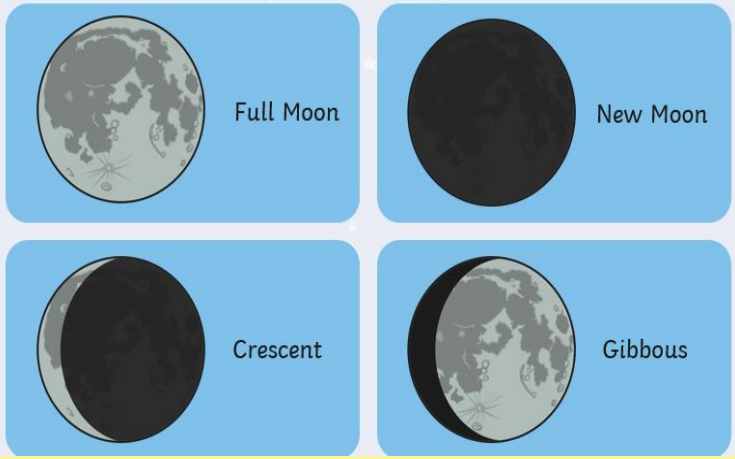

Why Does the Moon Appear to Change Shape?

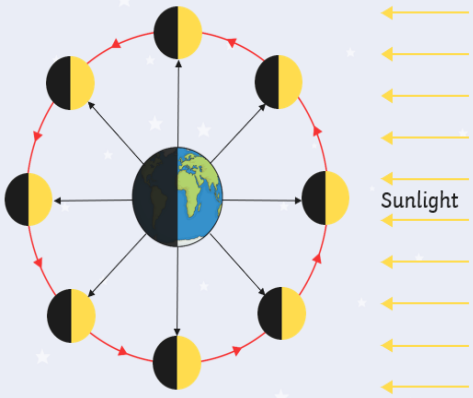

The Moon reflects the Sun's light.

What part we see of the Moon depends on where the Moon is when orbiting the Earth.

Waxing and Waning

Waning means that we can see less of the Moon.

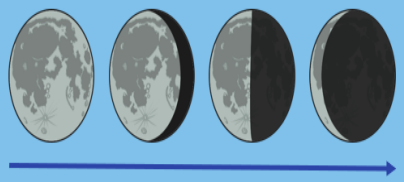

Waxing means that we can see more of the Moon.

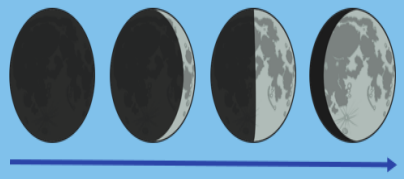

Crescent and Gibbous

A crescent moon is when we can only see a crescent-shaped area of the Moon.

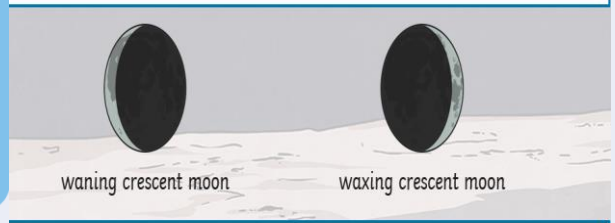

A gibbous moon is when a crescent-shaped area of the Moon cannot be seen.

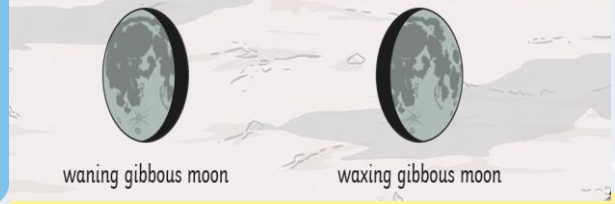

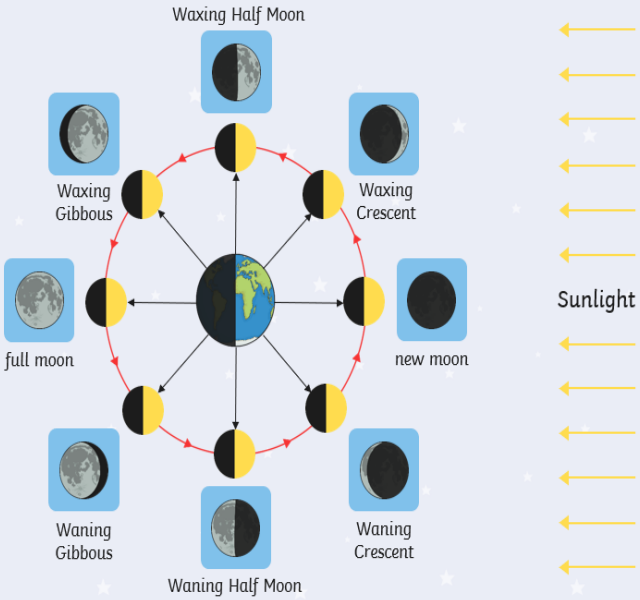

Friday 5th March 2021

In Science, I am learning about the moon and why it changes shape?

Can you explain the lunar cycle?

Lunar cycle
satellite orbit
reflect
surface crater.

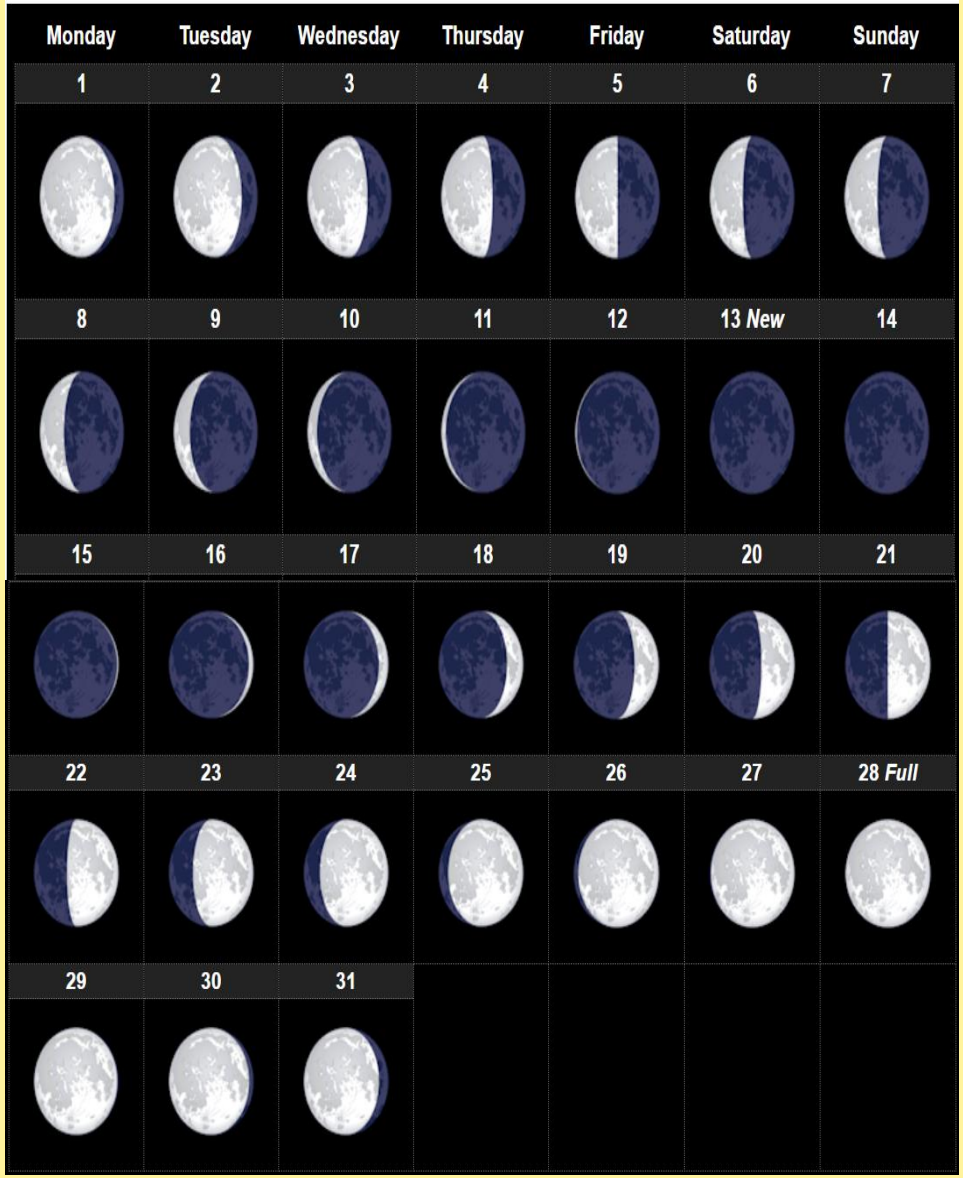

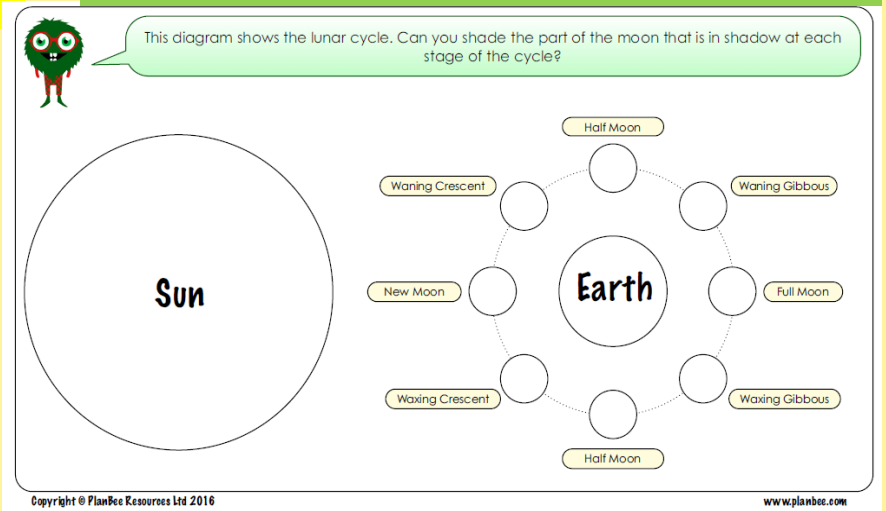

Look at the moon phases and lunar calendar. Complete your own calendar. Label each moon is it waxing or waning?

Mon	Tue	Wed	Thurs	Fri	Sat	Sun